Name _____ Date _____

1. Fill in the blanks to make true number sentences.

2 × 3 = 6 6 ÷ 3 = _____	1 × 3 = _____ _____ ÷ 3 = 1	7 × 3 = _____ _____ ÷ 3 = 7	9 × 3 = _____ ____ ÷ 3 = 9

2.

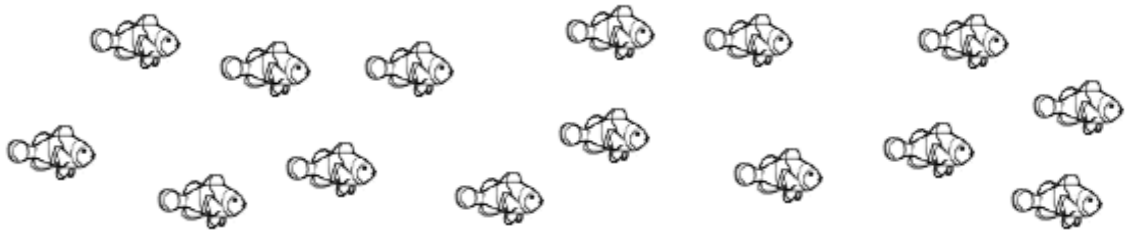

Ms. Gillette's pet fish are shown below. She keeps 3 fish in each tank.

   a. Circle to show how many fish tanks she has. Then, skip-count to find the total number of fish.

   b. Draw and label a tape diagram to represent the problem.

_____ ÷ 3 = _____

Ms. Gillette has _____ fish tanks.

©2015 Great Minds. eureka-math.org

3. Juan buys 18 meters of wire. He cuts the wire into pieces that are each 3 meters long. How many pieces of wire does he cut?

---

4. A teacher has 24 pencils. They are divided equally among 3 students. How many pencils does each student get?

---

5. There are 27 third-graders working in groups of 3. How many groups of third-graders are there?

©2015 Great Minds. eureka-math.org