Name _____ Date _____

1.

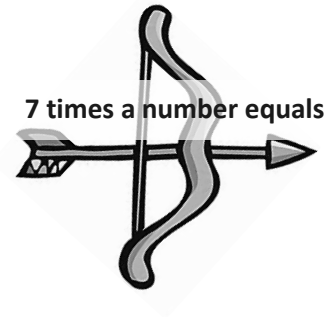

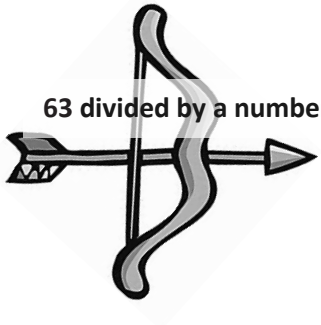

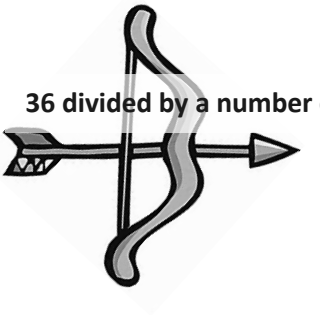

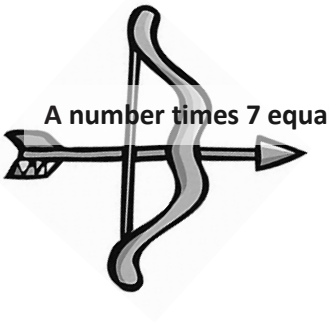

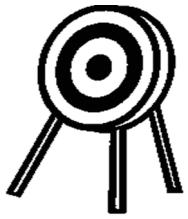

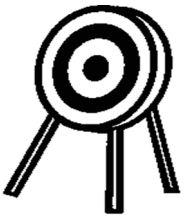

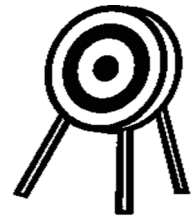

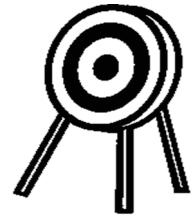

Match the words on the arrow to the correct equation on the target.

This work is derived from Eureka Math ™ and licensed by Great Minds. ©2015 Great Minds. eureka-math.org
G3-M3-SE-B2-v1.3.0-05.2015

2. Ari sells 6 boxes of pens at the school store.

   a. Each box of pens sells for $7. Draw a tape diagram, and label the total amount of money he makes as *m*. Write an equation, and solve for *m*.

   b. Each box contains 6 pens. Draw a tape diagram, and label the total number of pens as *p*. Write an equation, and solve for *p*.

---

3. Mr. Lucas divides 28 students into 7 equal groups for a project. Draw a tape diagram, and label the number of students in each group as *n*. Write an equation, and solve for *n*.

This work is derived from Eureka Math ™ and licensed by Great Minds. ©2015 Great Minds. eureka-math.org
G3-M3-SE-B2-v1.3.0-05.2015