Name _____ Date _____

1.

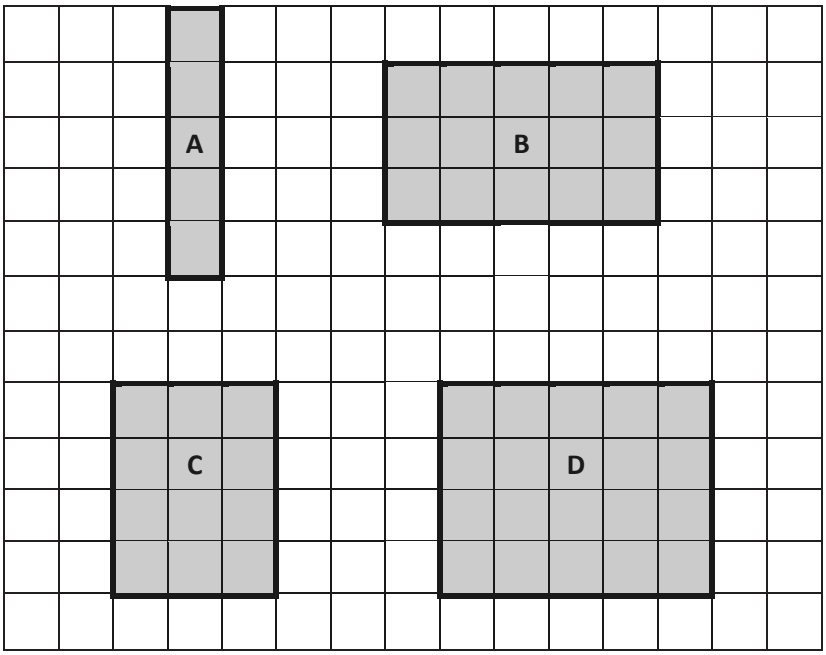

Each ☐ is 1 square unit. What is the area of each of the following rectangles?

A: _____ square units

B: _____

C: _____

D: _____

2. Each ☐ is 1 square unit. What is the area of each of the following rectangles?

a.

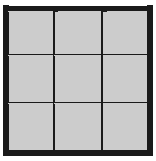

_____

b.

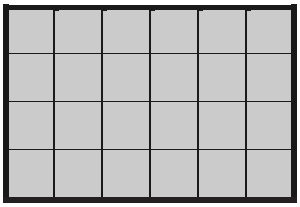

_____

c.

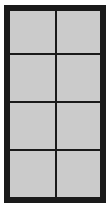

_____

d.

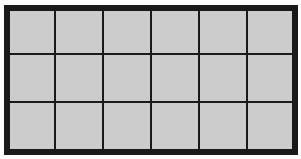

_____

This work is derived from Eureka Math ™ and licensed by Great Minds. ©2015 Great Minds. eureka-math.org
G3-M4-TE-1.3.0-05.2015

3.

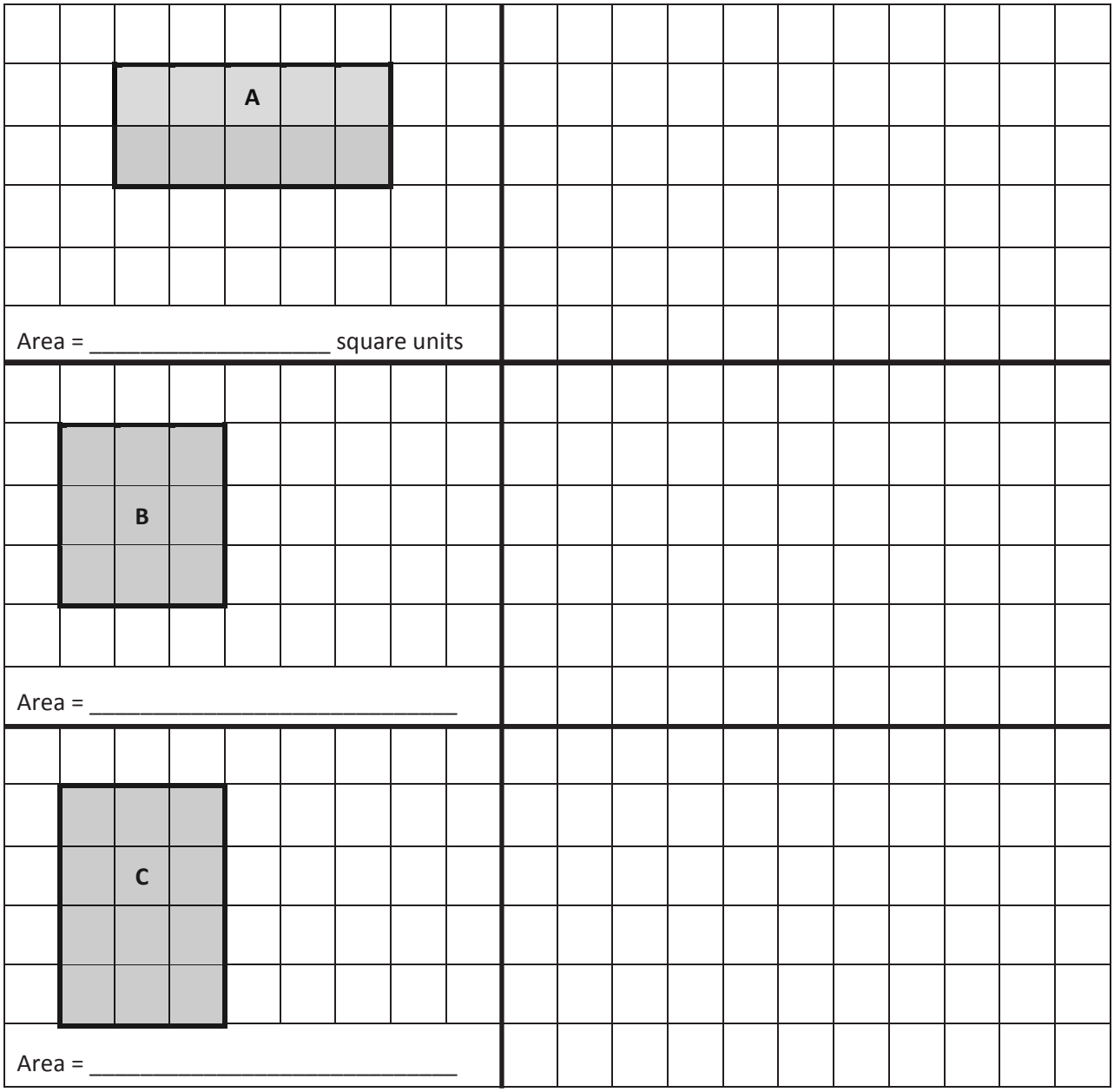

Each ☐ is 1 square unit. Write the area of each rectangle. Then, draw a different rectangle with the same area in the space provided.

This work is derived from Eureka Math ™ and licensed by Great Minds. ©2015 Great Minds. eureka-math.org
G3-M4-TE-1.3.0-05.2015