Name _____ Date _____

Each shape is 1 whole. Estimate to equally partition the shape and shade to show the given fraction.

1.

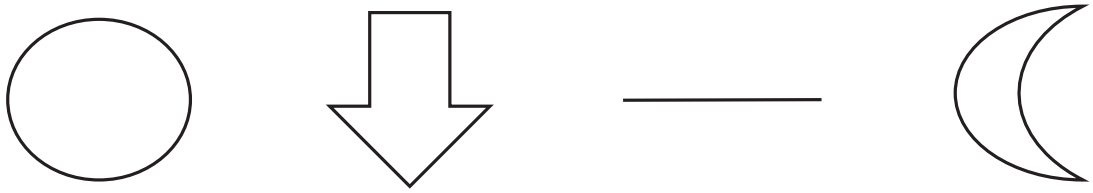

1 half

A B C D

2.

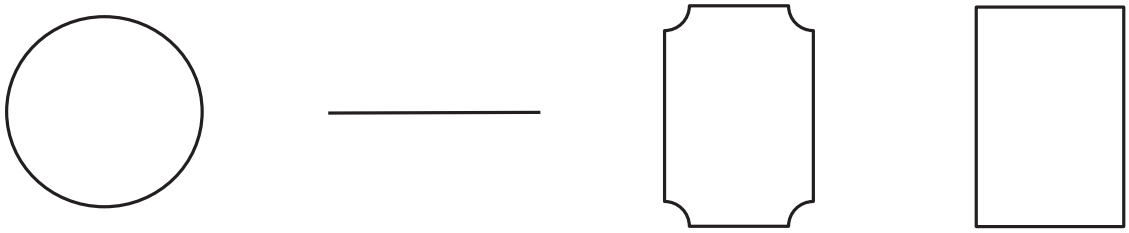

1 fourth

A B C D

3.

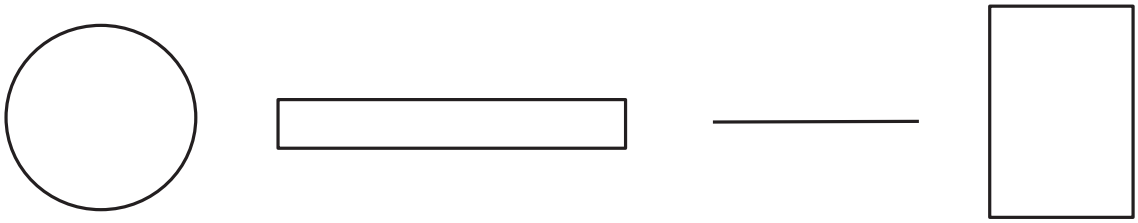

1 third

A B C D

©2015 Great Minds. eureka-math.org
G3-M5-SE-1.3.1-11.2015

4. Each of the shapes represents 1 whole. Match each shape to its fraction.

1 fifth

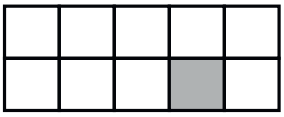

1 twelfth

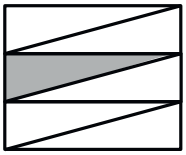

1 third

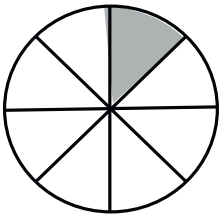

1 fourth

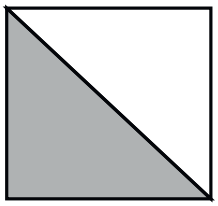

1 half

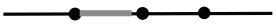

1 eighth

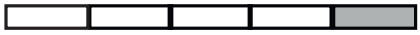

1 tenth

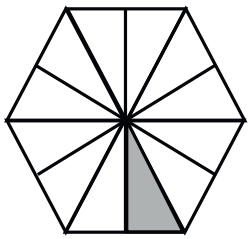

1 sixth

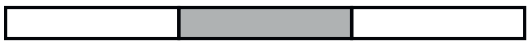

©2015 Great Minds. eureka-math.org
G3-M5-SE-1.3.1-11.2015