Name _____ Date _____

1. Complete the chart by answering true or false.

Attribute	Polygon	True or False
Example: **3 Sides**	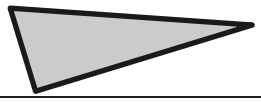	True
4 Sides	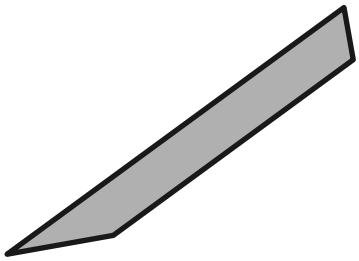	
2 Sets of Parallel Sides	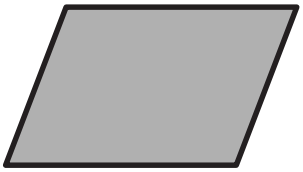	
4 Right Angles	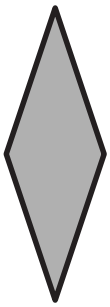	
Quadrilateral	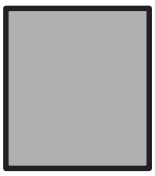	

©2015 Great Minds. eureka-math.org
G3-M7-TE-1.3.1-01.2016

2. a.

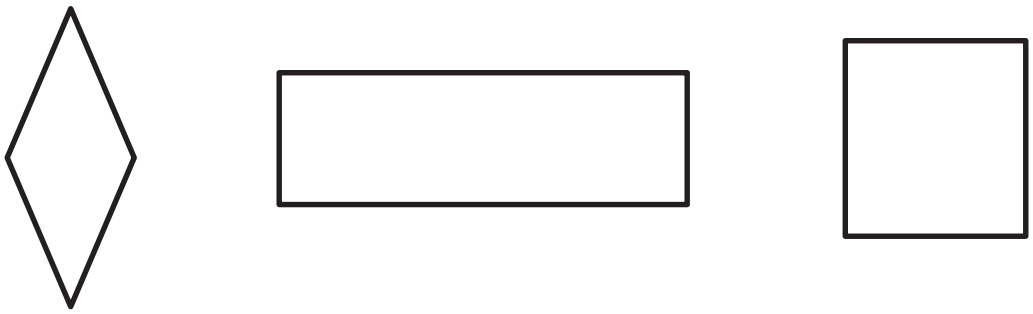

Each quadrilateral below has at least 1 set of parallel sides. Trace each set of parallel sides with a colored pencil.

b. Using a straightedge, sketch a different quadrilateral with at least 1 set of parallel sides.

©2015 Great Minds. eureka-math.org
G3-M7-TE-1.3.1-01.2016