Name _____ Date _____

1.

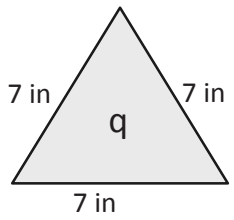

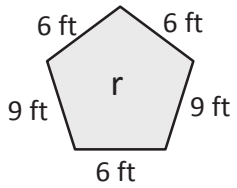

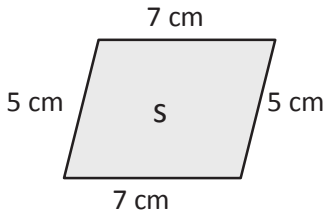

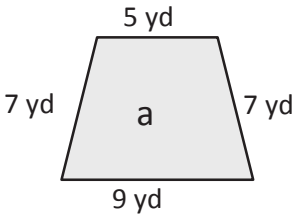

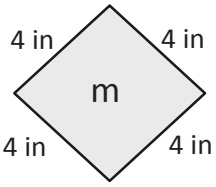

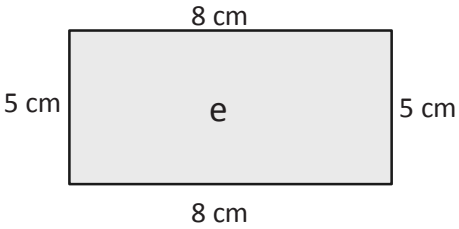

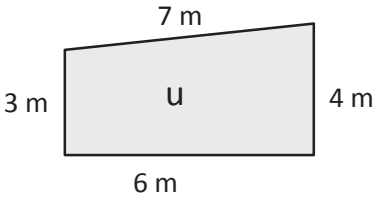

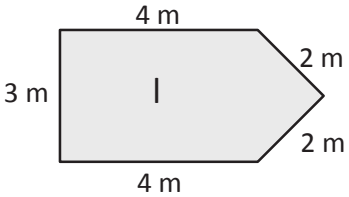

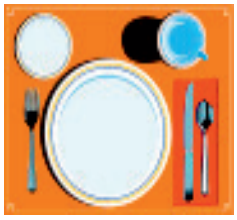

Find the perimeters of the shapes below. Include the units in your equations. Match the letter inside each shape to its perimeter to solve the riddle. The first one has been done for you.

P = 7 in + 7 in + 7 in

P = 21 in

What kind of meals do math teachers eat?

____	____	____	____	____	____		____	____	____	____	____ !
24	21	20	28	36	26		16	26	28	15	24

©2015 Great Minds. eureka-math.org
G3-M7-TE-1.3.1-01.2016

2.

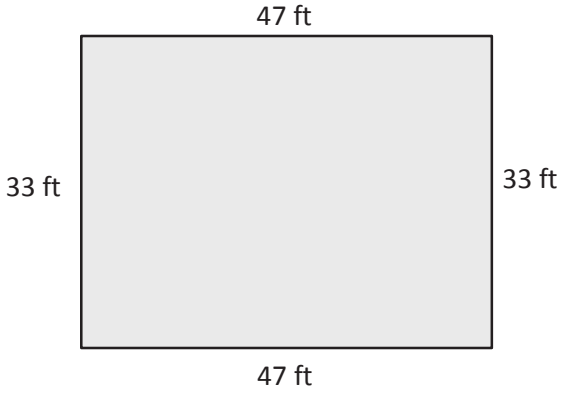

Alicia's rectangular garden is 33 feet long and 47 feet wide. What is the perimeter of Alicia's garden?

3.

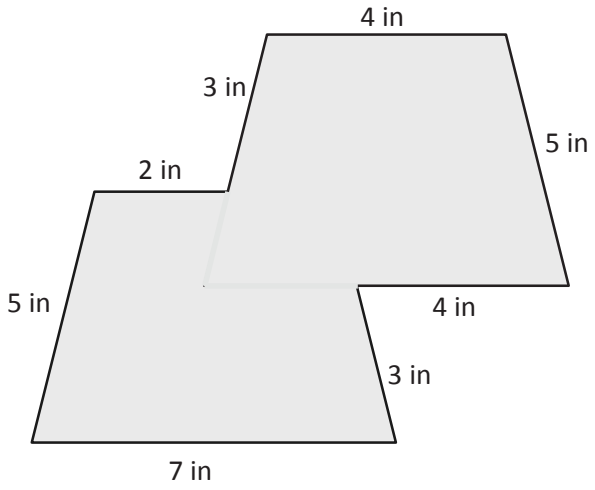

Jaques measured the side lengths of the shape below.

a. Find the perimeter of Jaques's shape.

b. Jaques says his shape is an octagon. Is he right? Why or why not?

©2015 Great Minds. eureka-math.org
G3-M7-TE-1.3.1-01.2016